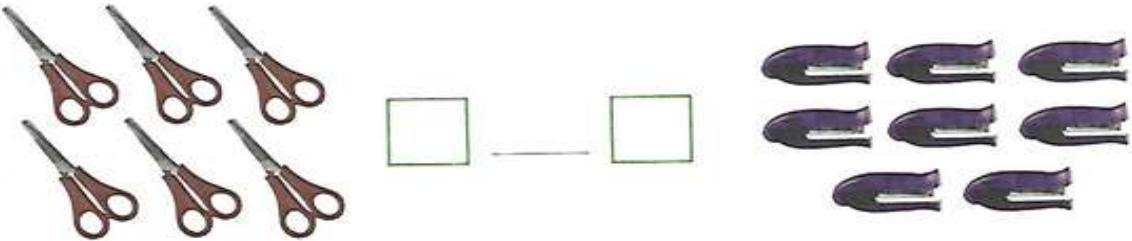
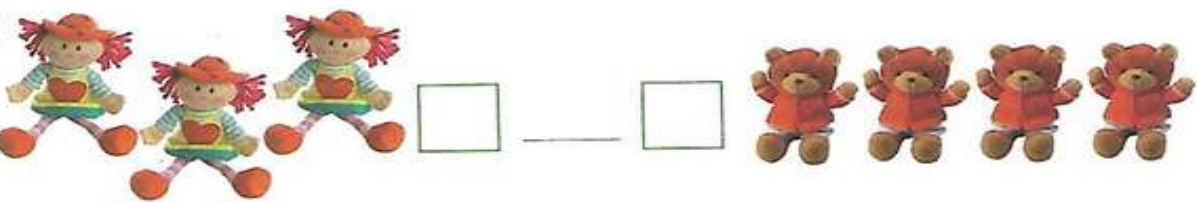



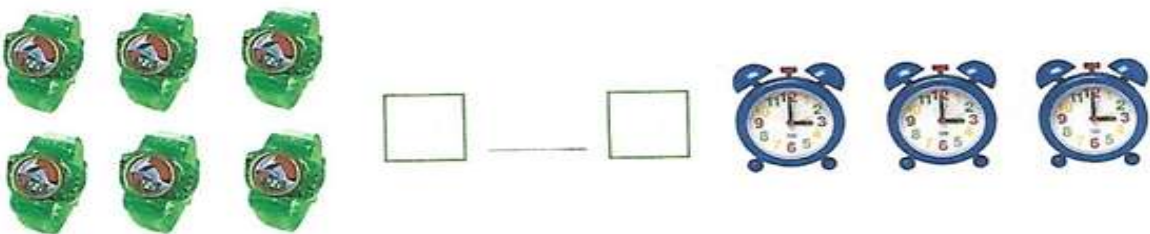
1º TRIMESTRE – ATIVIDADES DE MATEMÁTICA

1. Conte os elementos de cada grupo. Em seguida, escreva as quantidades e use os sinais de = ou \neq .

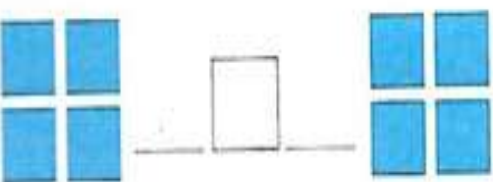
a)  \neq

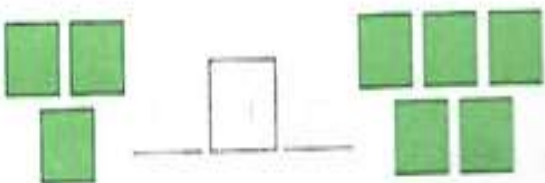
b)  \neq

c)  \neq

d)  \neq

2. Conte os quadradinhos. Em seguida, registre as quantidades e complete corretamente com os sinais = ou \neq .

a)  \neq

b)  \neq

Você mora no meu coração!

